**FREEDOM EXAMS**
**END OF THIRD TERM EXAMINATION 2021**
**NUMERACY**
**KG1**

**Count and write the numerals**

**1.**

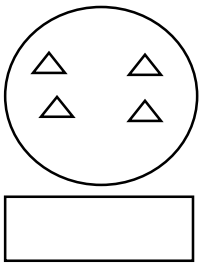

**2.**

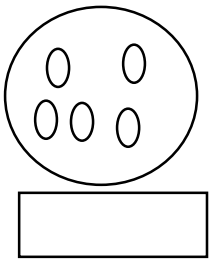

**3.**

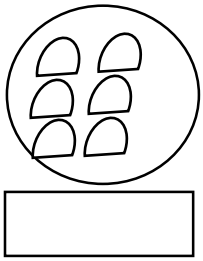

**4.**

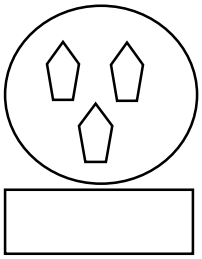

**5.**

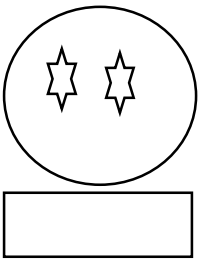

**1. Fill in the blank spaces for the numerals.**

| | | | | | | | | |
|---|---|---|---|---|---|---|---|---|
| **1** | | **3** | | **5** | | **7** | | **9** |
| **10** | | **12** | | **14** | | **16** | | **18** |
| | **20** | | | | | | | |

**2. Choose the name for these shapes**

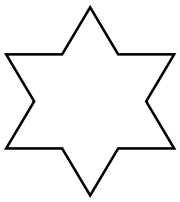

**a. Circle** **b. Star**

**3.**

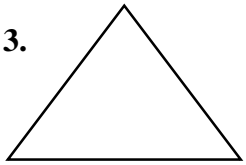

a. **Triangle** b. **Square**

4. **Cross (X) the odd one in each group with a crayon.**

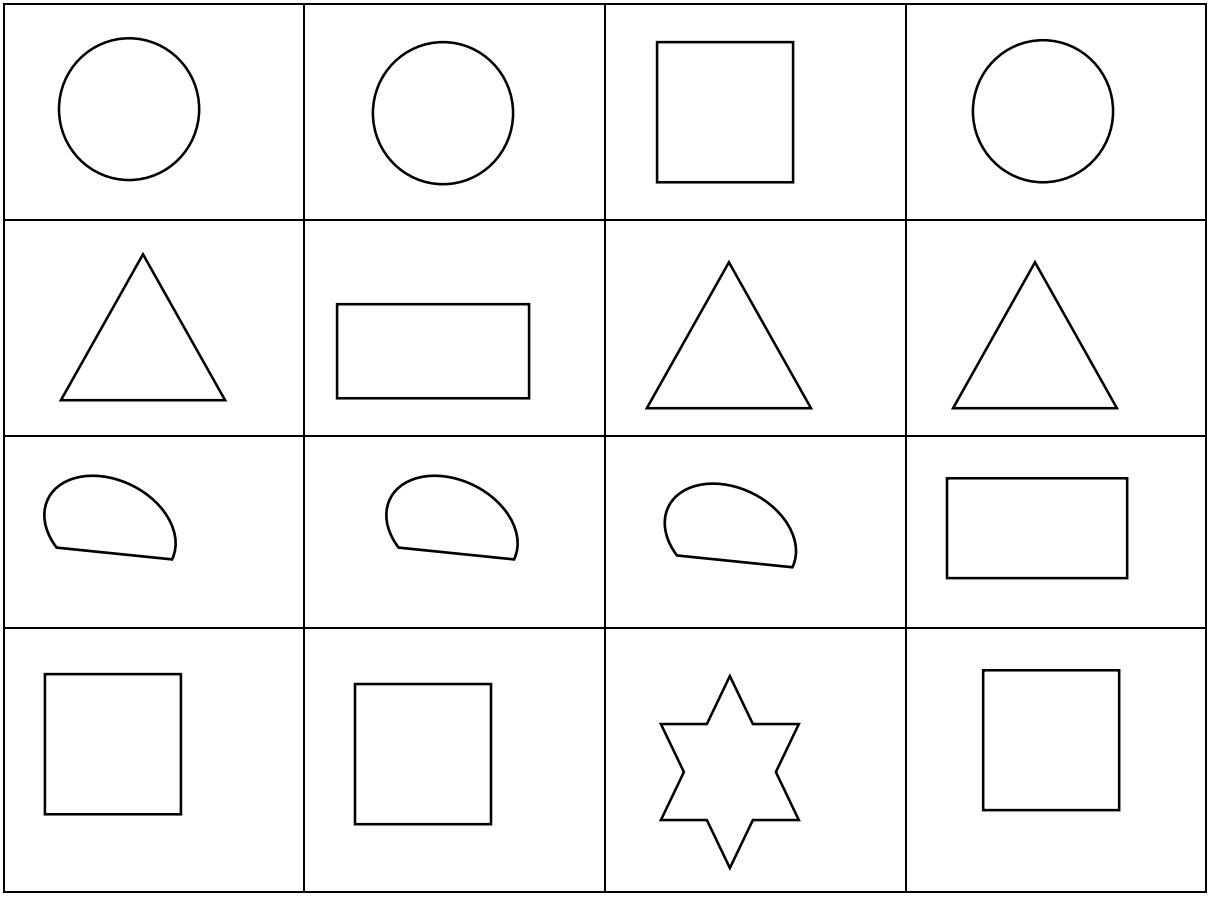

5. **Match each numeral to its name and trace**

| | |
|---|---|
| 1 | Two |
| 2 | Four |
| 3 | One |
| 4 | Three |